Cell Division Worksheet

Matching: Match the questions below with the proper answers that follow them. Write the proper letter in the blanks.

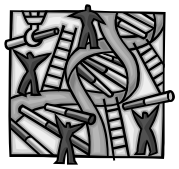

QUESTIONS:

_____ 1. What is mitosis?

_____ 2. In order, what are the four main stages of mitosis?

_____ 3. What is the name of the stage a cell goes through just prior to mitosis?

_____ 4. What is the main event of interphase?

_____ 5. What are two important events of prophase?

_____ 6. What is the main event of metaphase?

_____ 7. What structure is involved in moving chromosomes during mitosis?

_____ 8. What is the main event of anaphase?

_____ 9. What are two important events of telophase?

_____ 10. At the completion of mitosis when the cell divides, what name is give to the two new cells?

_____ 11. You began life as a one-cell structure called a zygote. What process then took place over and over to build a body containing billions of cells?

_____ 12. What are the 3 stages of interphase?

_____ 13. How long does the cell cycle take in an average animal cell?

ANSWERS:

A. G_1, S, G_2

B. The chromosomes (DNA) in the nucleus of the cell make identical copies of themselves.

C. The chromosomes move toward and line up along the center, equator, of the cell.

D. The nuclear membrane disappears and the chromosomes become distinct.

E. 12-24 hours

F. The nuclear membranes form around each of the two sets of chromosomes, and the cell divides into two daughter cells.

G. Prophase, metaphase, anaphase, and telophase

H. Daughter cells

I. Spindle fibers

J. Division of the nucleus of the cell (usually followed by division of the cell itself)

K. The spindle fibers pull one set of chromosomes to one side of the cell and an identical set to the opposite side of the cell.

L. Interphase

M. Mitosis

STAGES OF CELLULAR DIVISION

Directions: Number the following six stages of cell division in animal cells in the proper order. Then label each stage (interphase, prophase, metaphase, anaphase, telophase, cytokinesis).

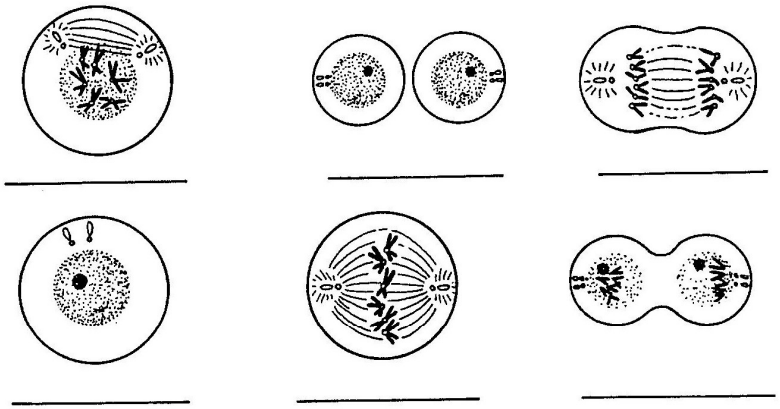

Directions: Do the same for the plant cell below. Also label the cell plate!

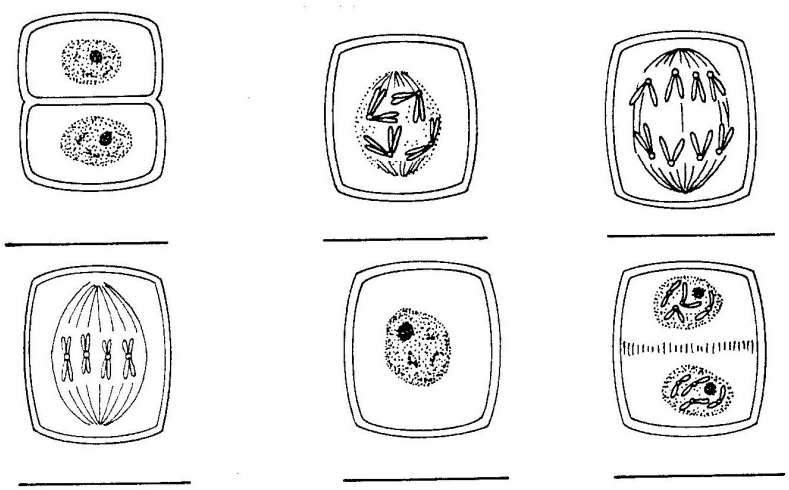